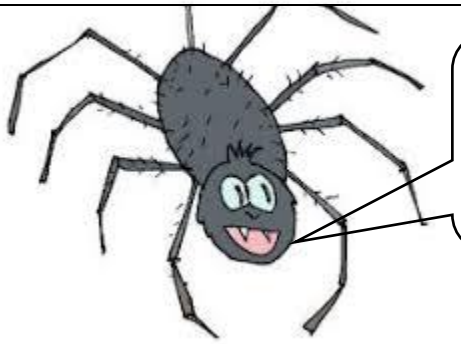

Hi I am Sidney. Can you help me with some maths? Can you tell me if these groups are equal?

Put a tick in the equal group.

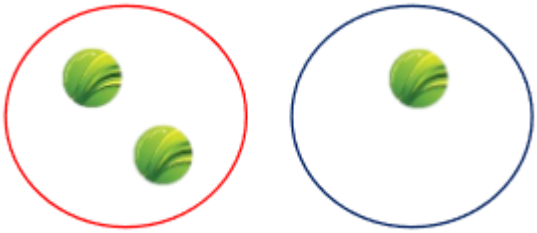

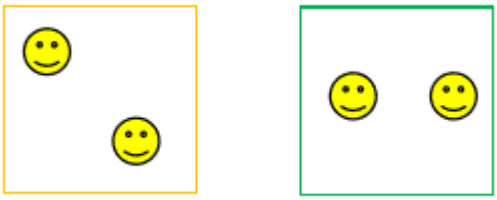

Put a tick in the equal group.

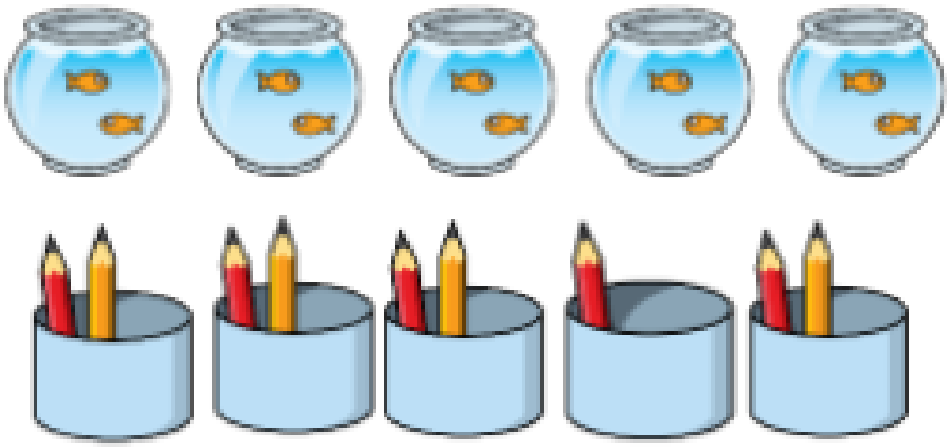

Put a tick in the equal group.

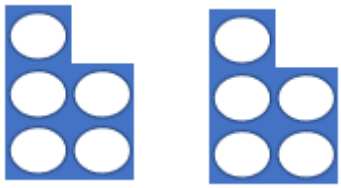

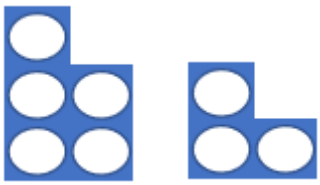

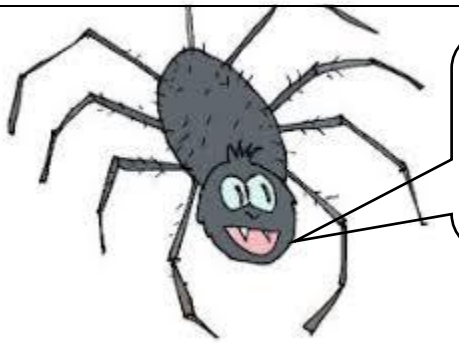

Hi I am Sidney. Can you help me with some maths? I am trying to count the groups.

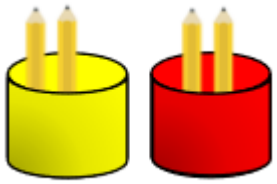

There are 2 groups of 2 pencils.

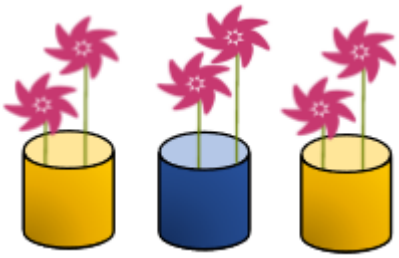

There are __ groups of __ flowers.

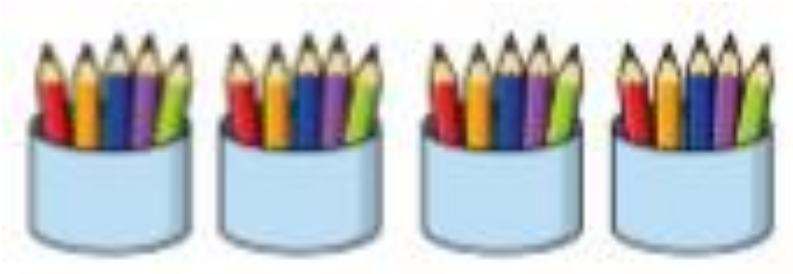

There are __ groups of __ pencils.

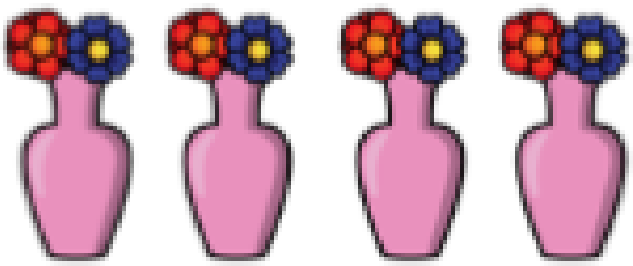

There are __ groups of __ flowers.

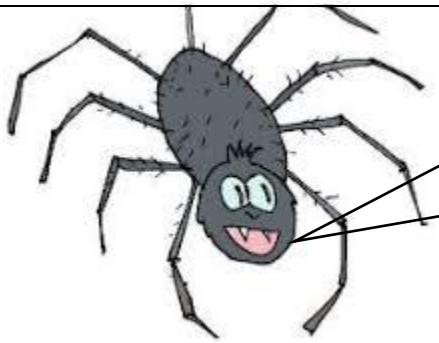

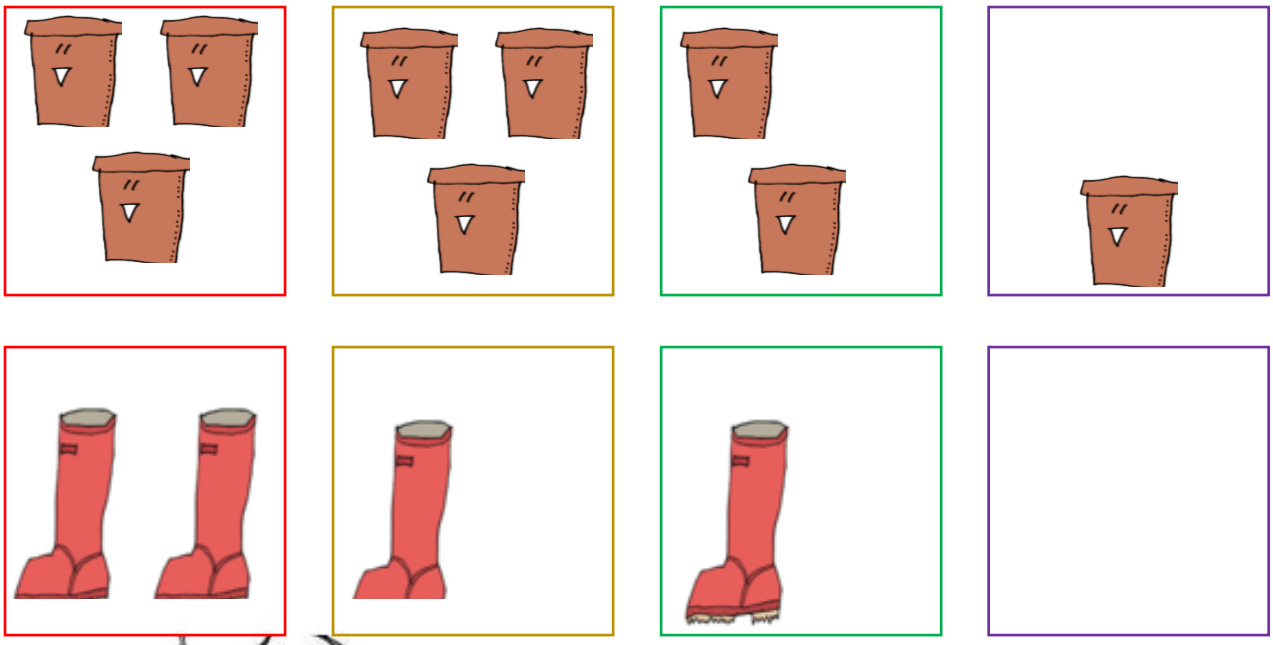

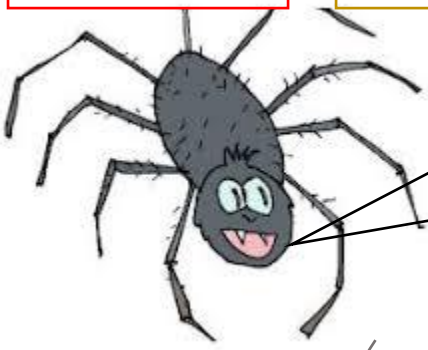

Hi I am Sidney. Can you help me with some maths? I am trying to make these groups equal. Can you help?

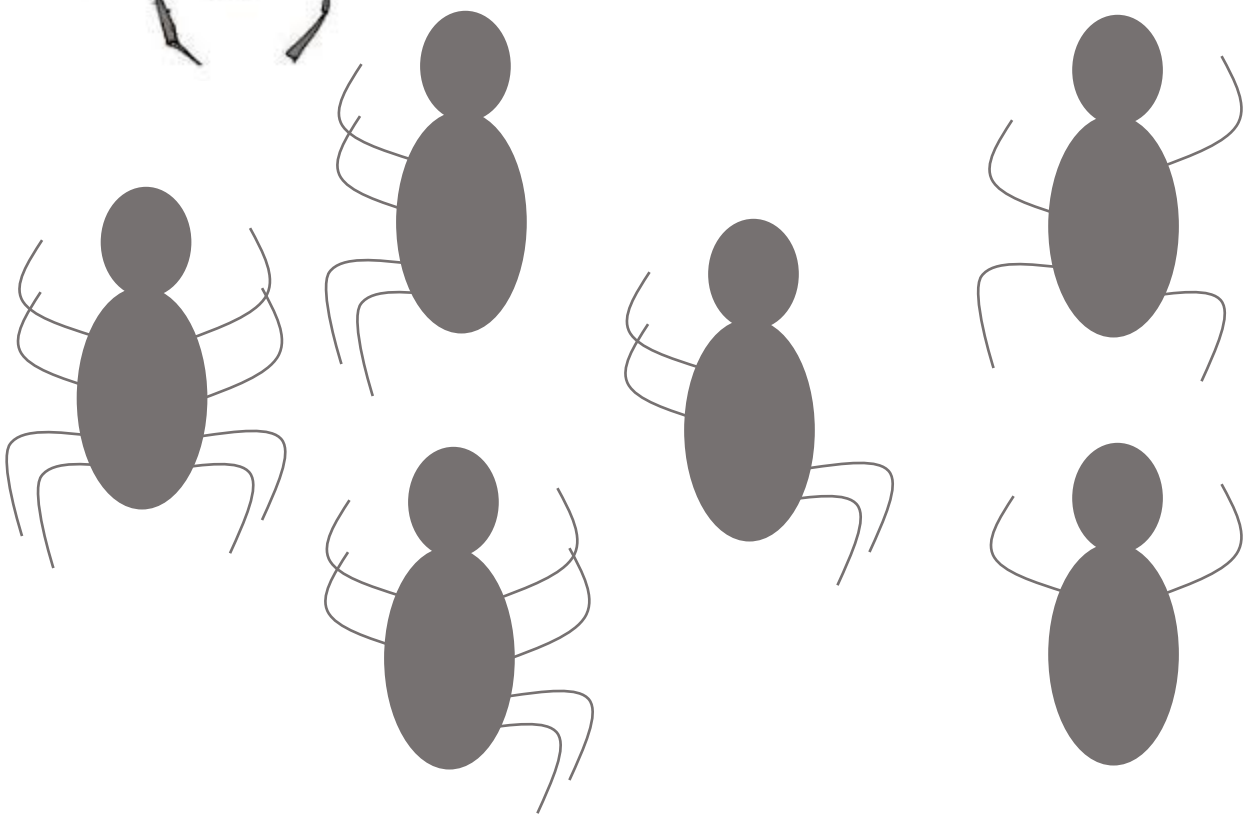

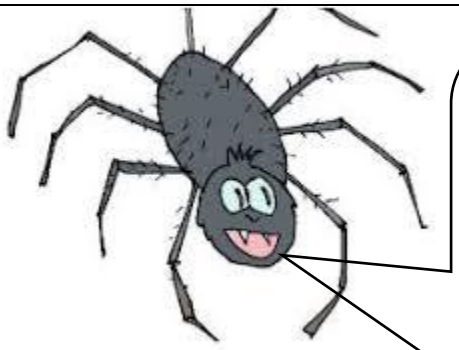

Can you help my spider friends?

Can you draw in their legs?

Hi I am Sidney. I have a challenge for you.

Can you make some equal groups using objects at home?

Draw them in the box below and write in how many groups there are.

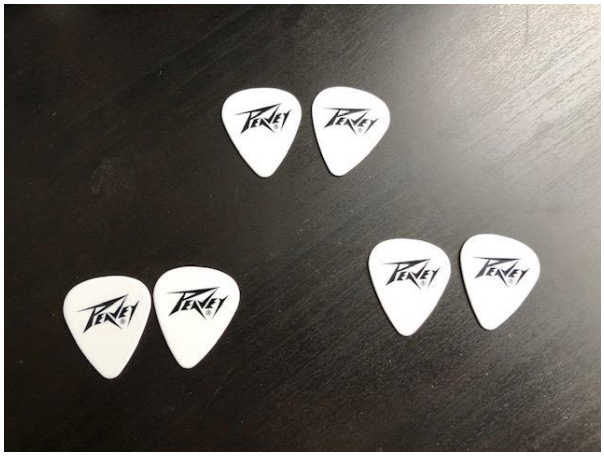

There are 3 groups of 2 guitar picks

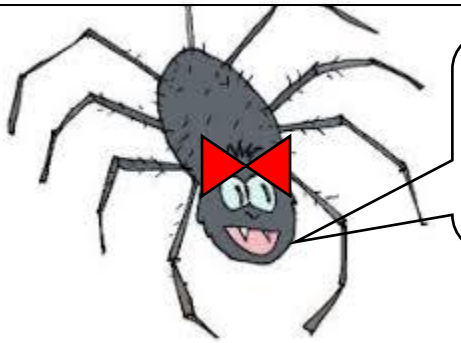

Hi I am Susie. Can you help me with some maths? Can you tell me if these groups are equal?

Put a tick in the equal group.

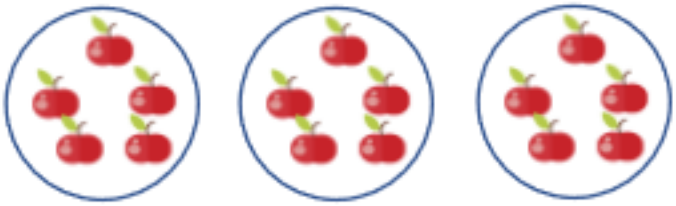

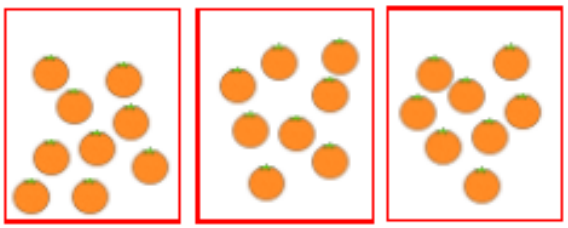

Put a tick in the equal group.

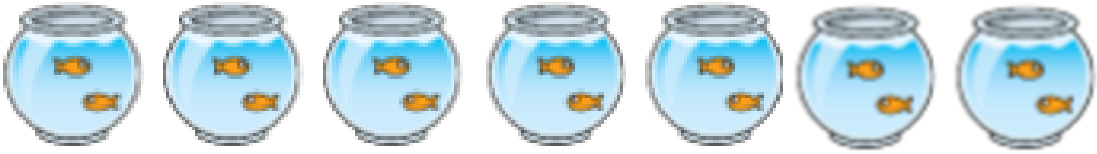

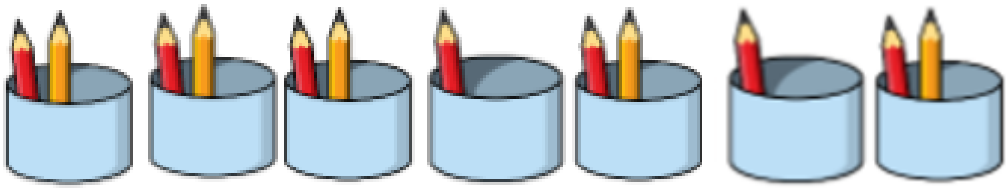

Put a tick in the equal group.

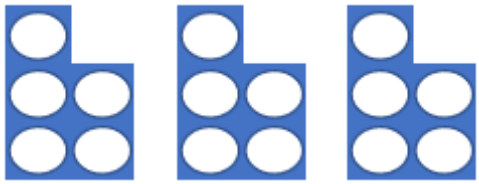

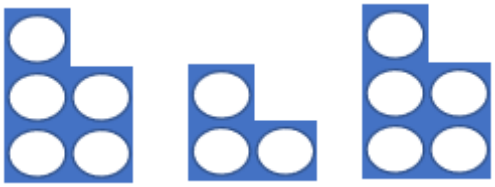

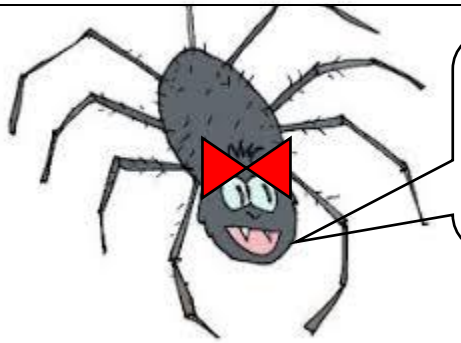

Hi I am Susie. Can you help me with some maths? I am trying to count the groups

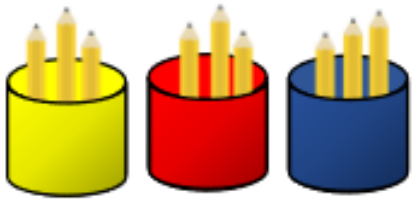

There are 3 groups of 3 pencils.

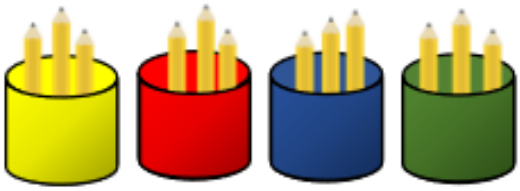

There are _ groups of _ pencils.

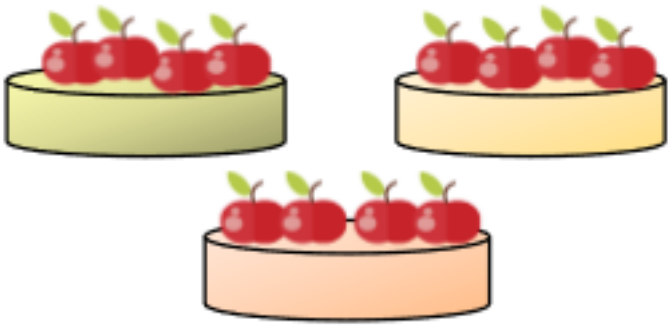

There are __ groups of __ apples.

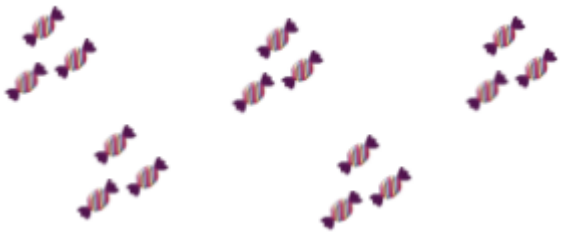

There are __ groups of __ sweets.

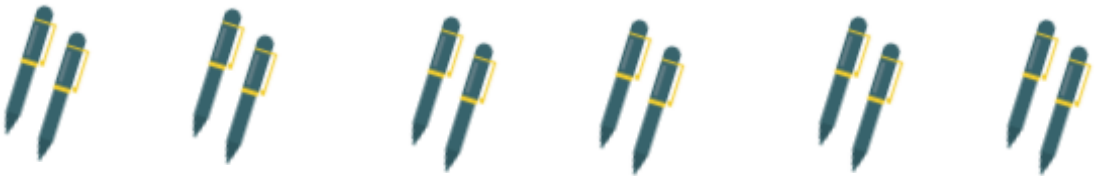

There are __ groups of __ pens.

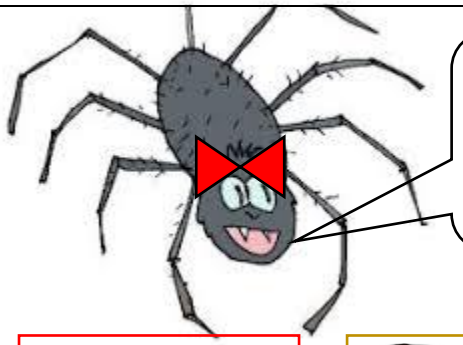

Hi I am Susie. Can you help me with some maths? I am trying to make these groups equal. Can you help?

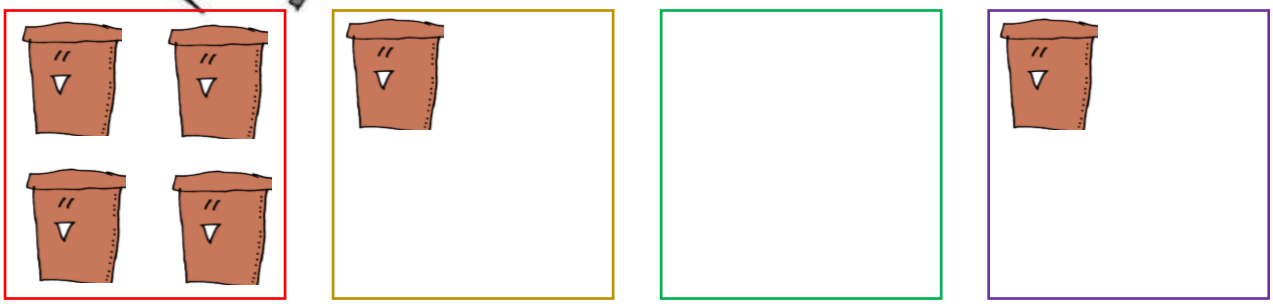

There are ___ groups of ___ flower pots.

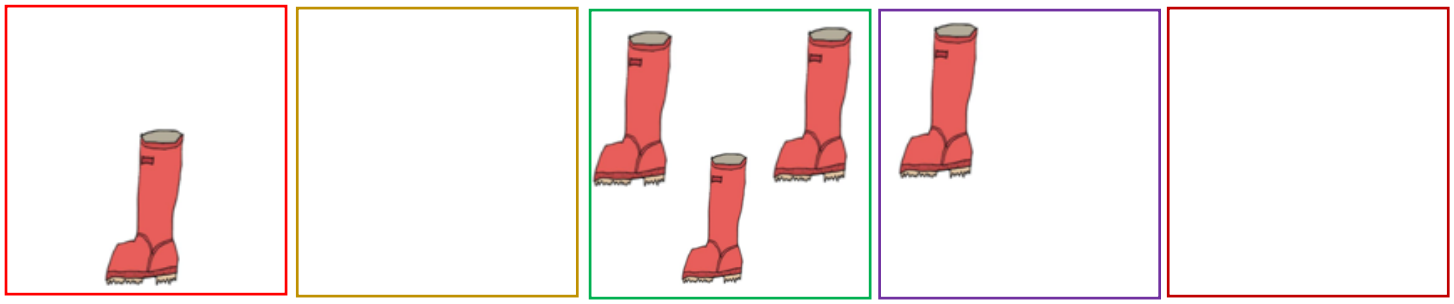

There are ___ groups of ___ red welly boots.

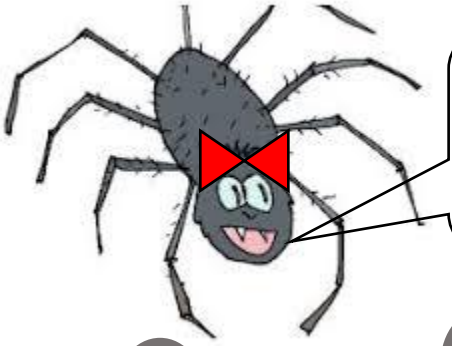

Can you help my spider friends?

Can you draw in their legs?

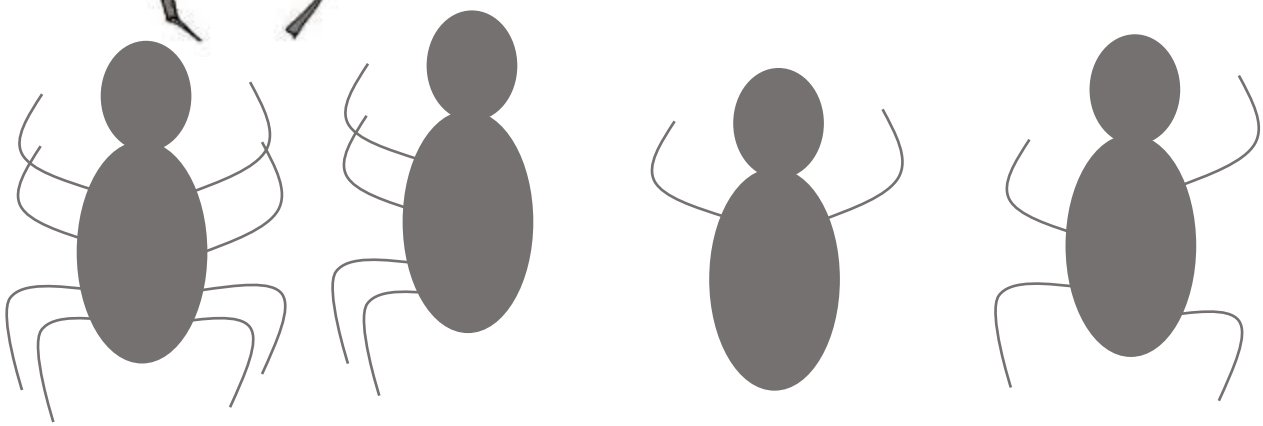

There are ___ spiders with ___ legs.

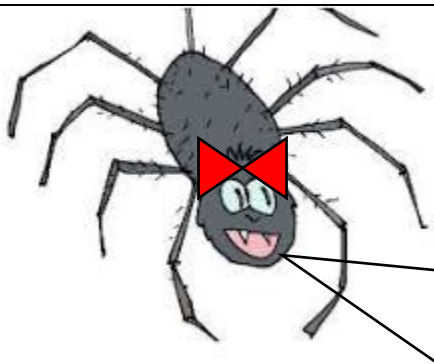

Hi I am Susie. I have a challenge for you.

Can you make some equal groups using objects at home?

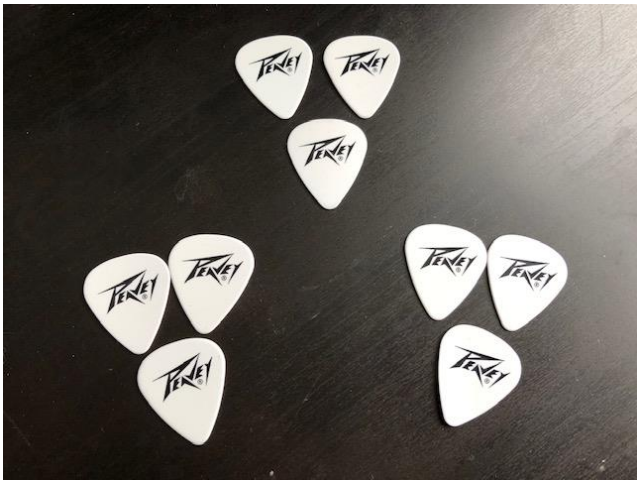

Draw them in the box below and write in how many groups there are.

There are 3 groups of 3 guitar picks