Name:

Telling the time

One

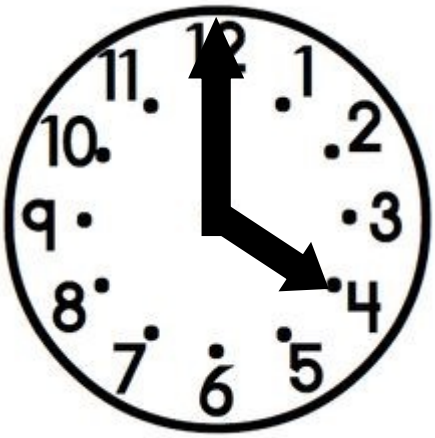

_____o'clock

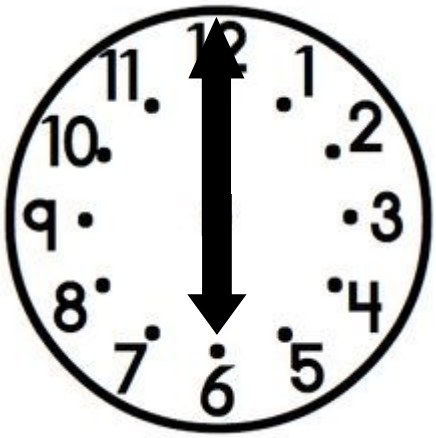

_____o'clock

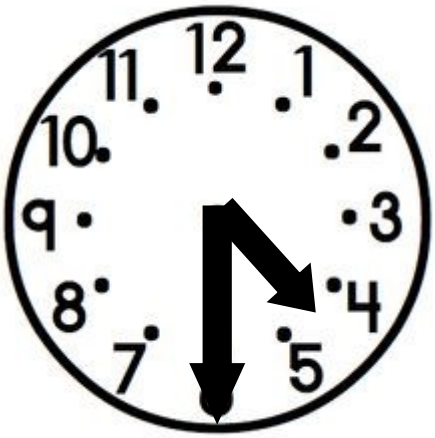

Half past_____

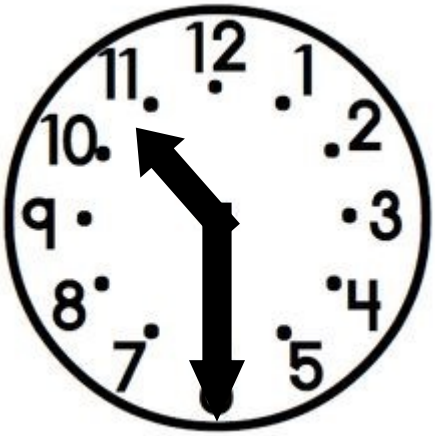

Half past _____

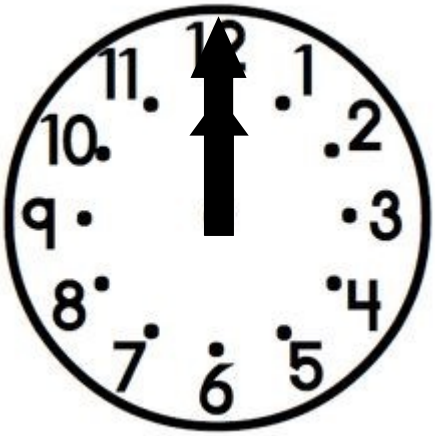

_____o'clock

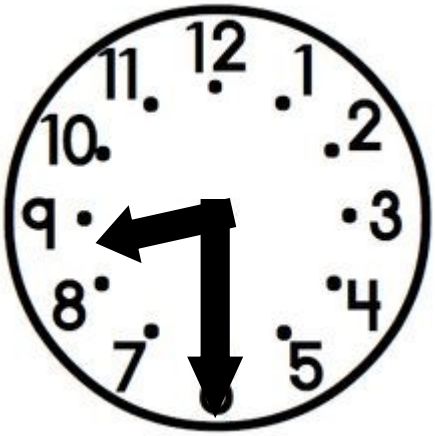

Half past _____

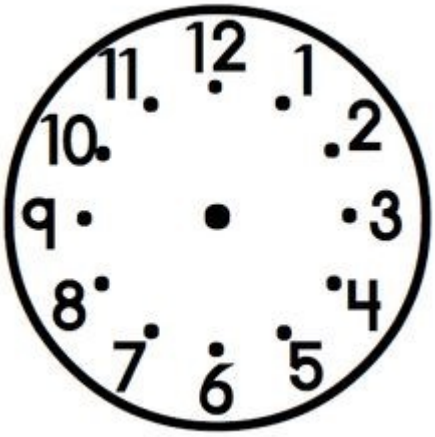

Half past 1

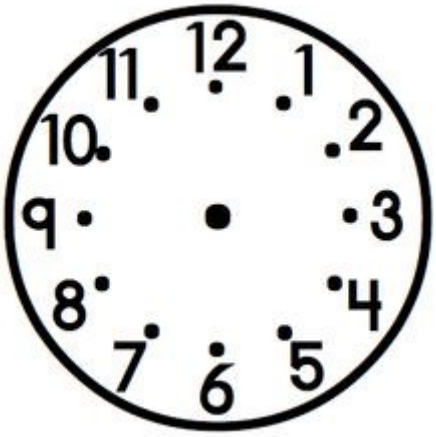

Half past 3

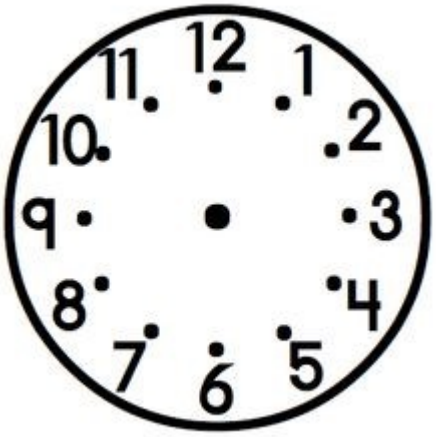

Half past 9

Name:

Telling the time

Two

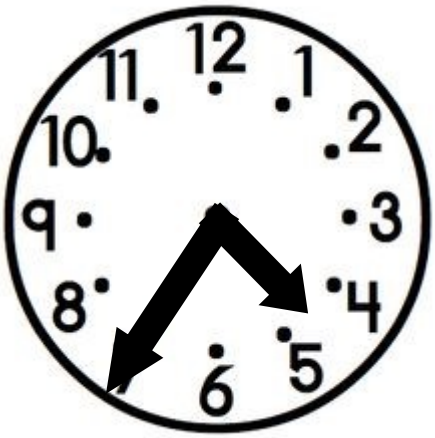

_____

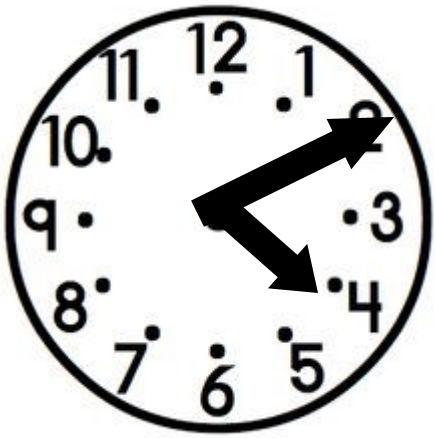

_____

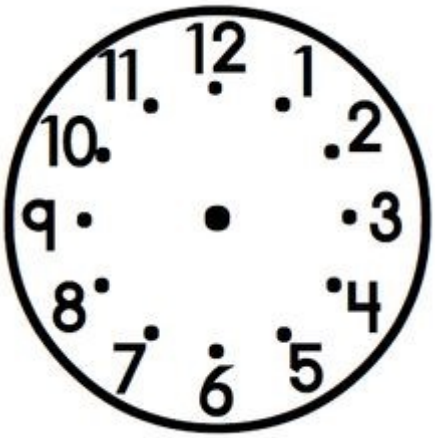

Ten to three

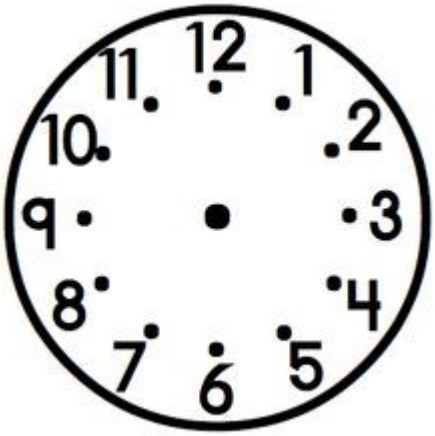

Half past seven

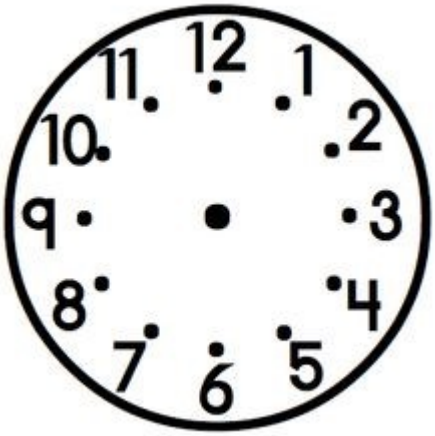

Quarter to six

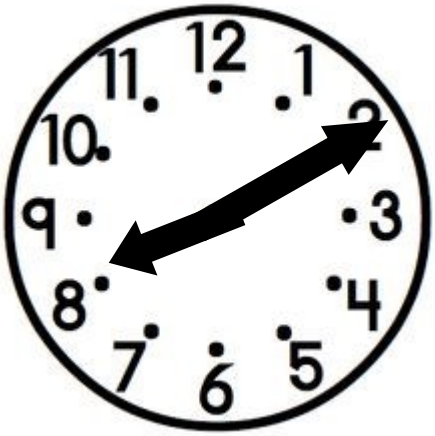

_____

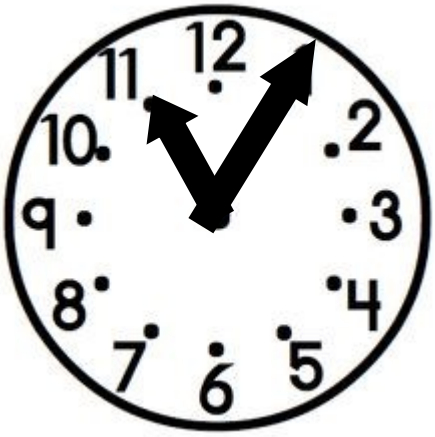

_____

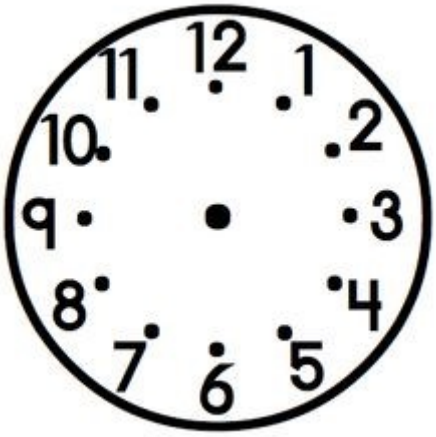

Five to nine

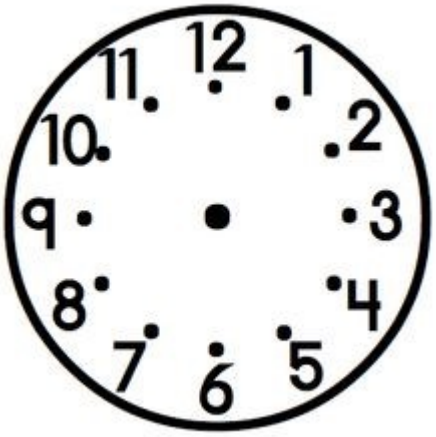

Twenty past four

Name:

Telling the time

Three

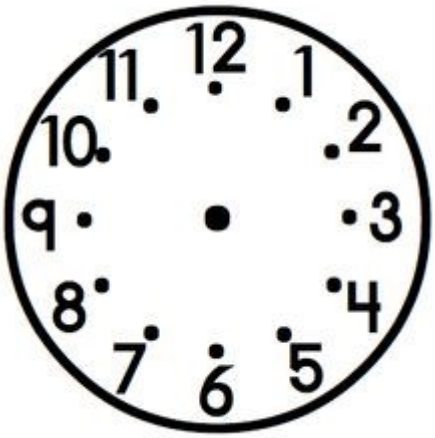

Half past six

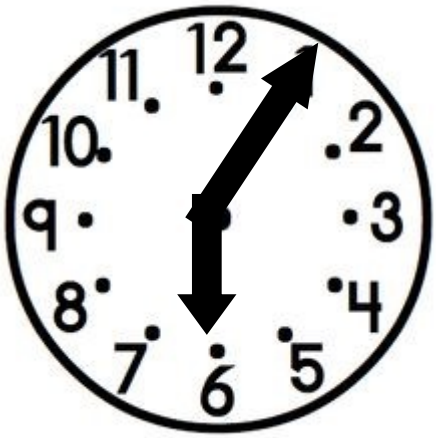

_____

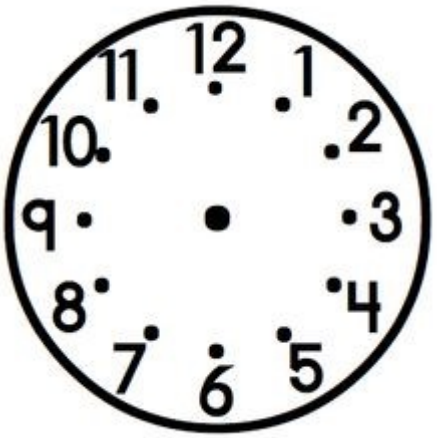

Twenty past seven

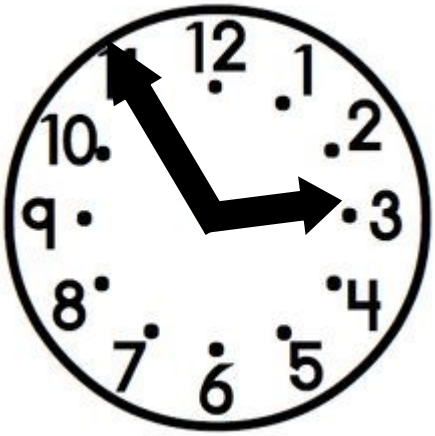

_____

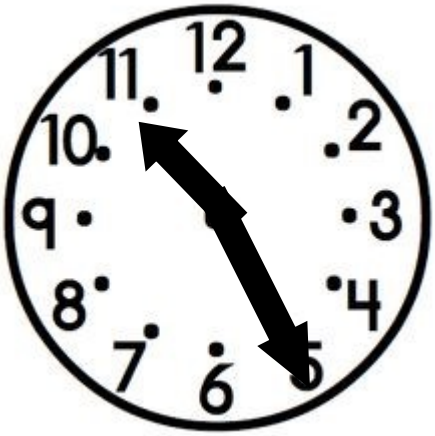

_____

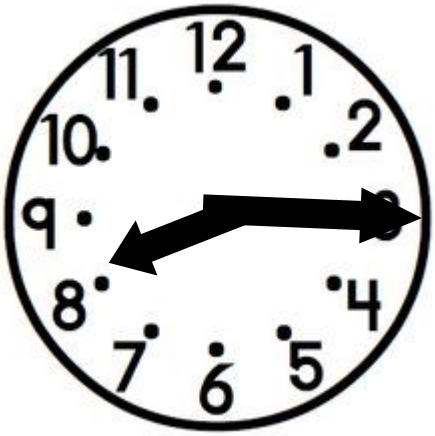

_____

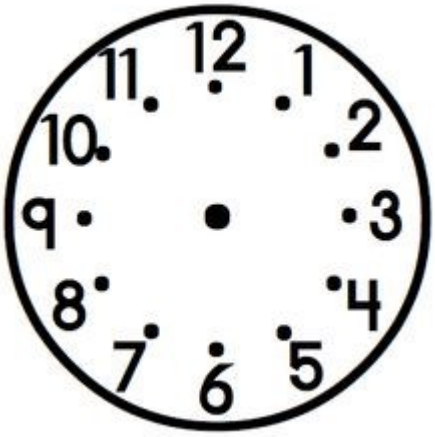

Twenty past seven

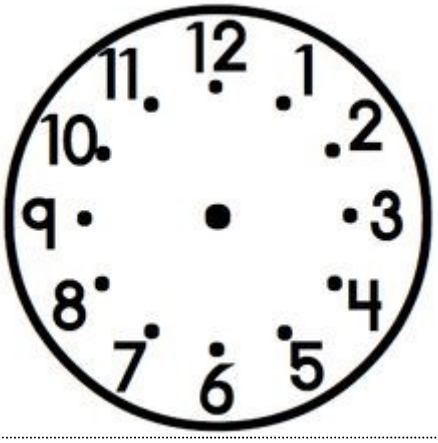

One hour after half past three

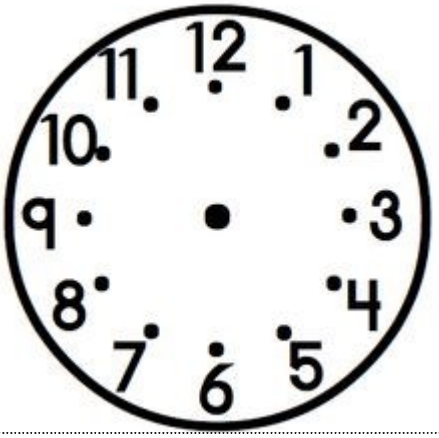

Half an hour after half past 8

Name:

Telling the time

Four

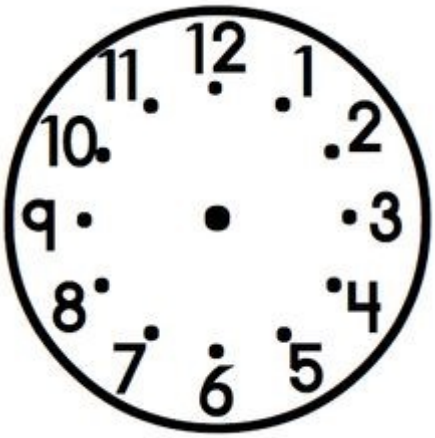

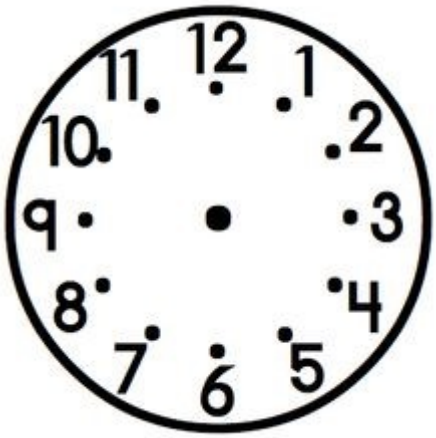

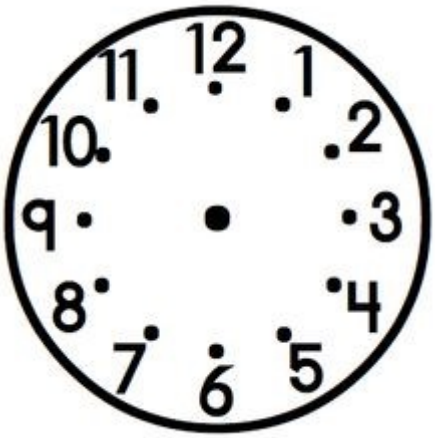

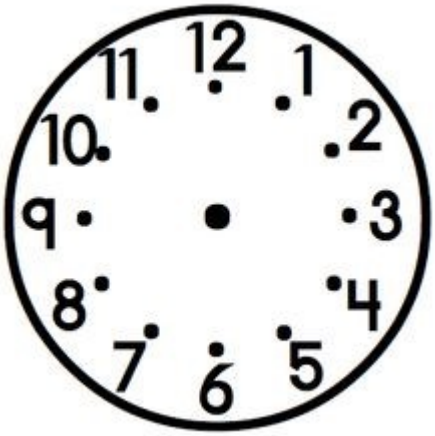

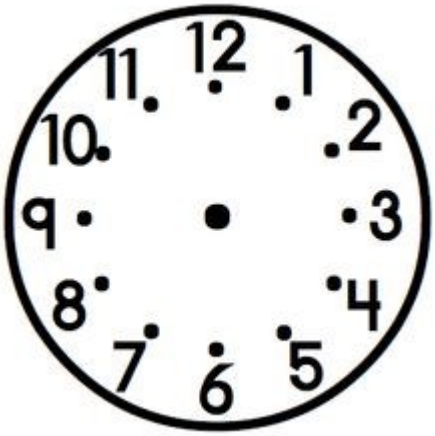

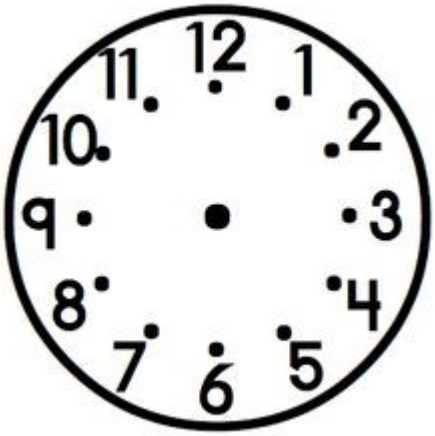

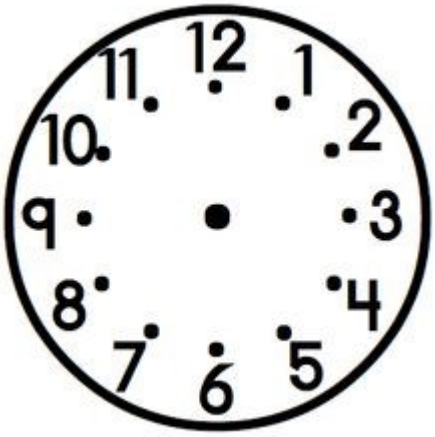

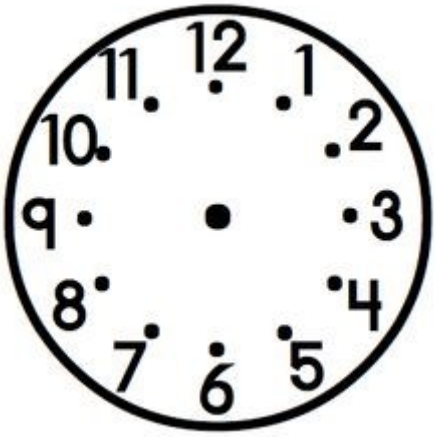

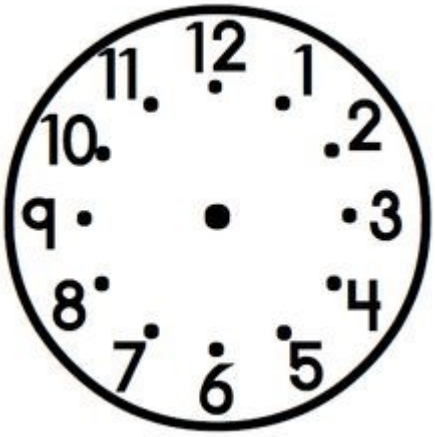

Name:

Telling the time

Five

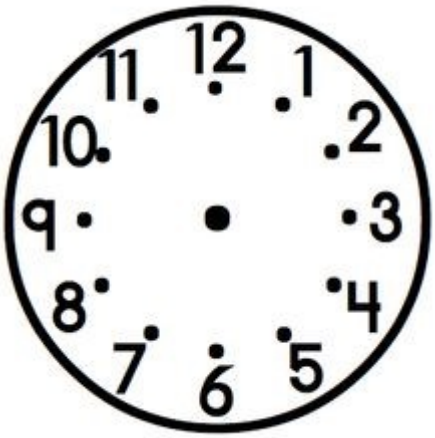

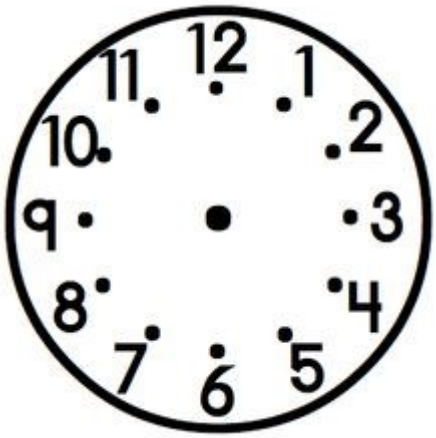

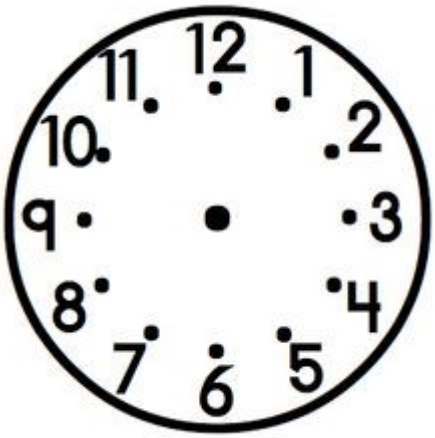

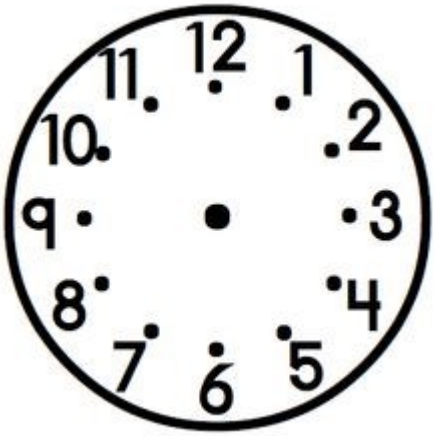

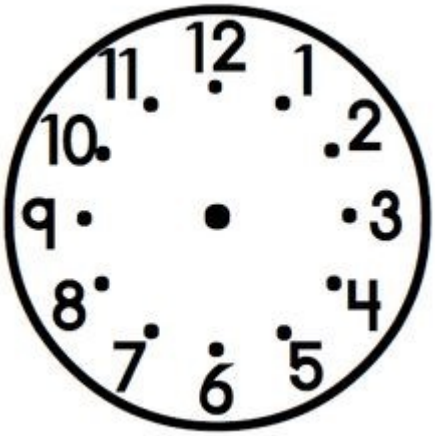

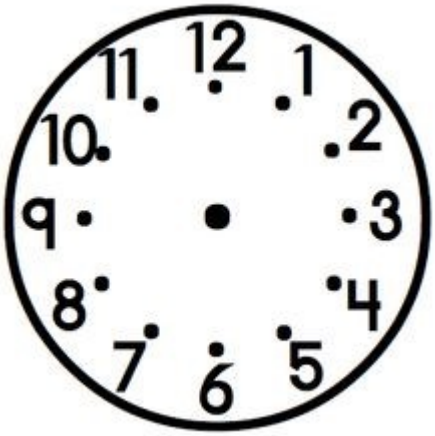

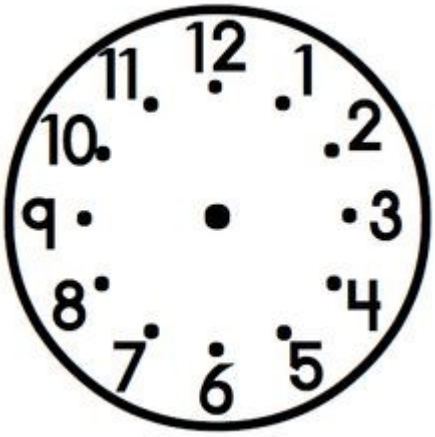

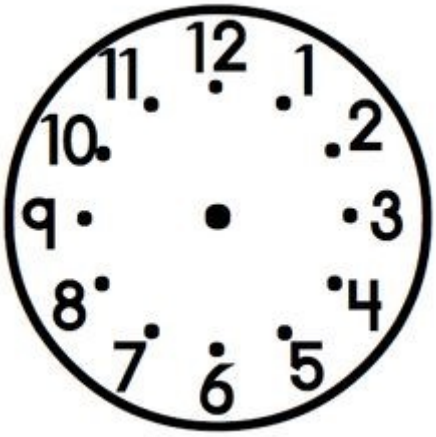

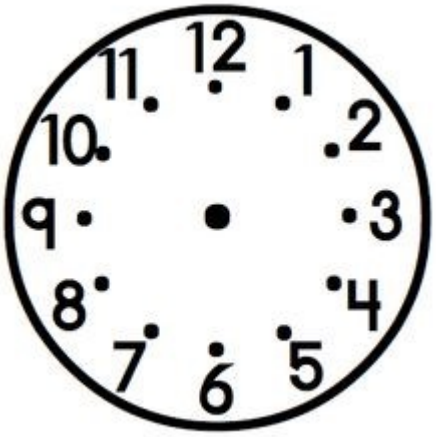