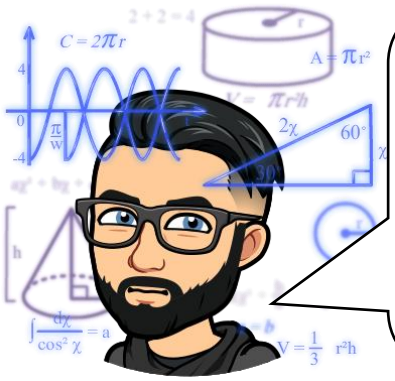

Money, Money, Money.

This week we are going to be looking at money. Lots of us use money every day and it is a big part of our world. We are first going to look at recognising different coins and their value.

What is the value of each coin?

A. 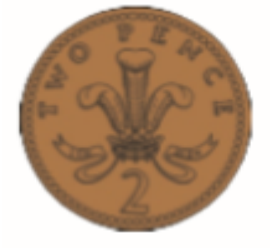 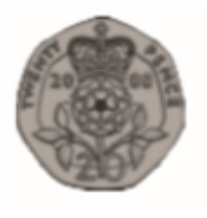

What is the value of each coin?

A. 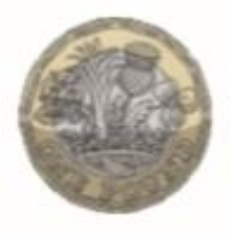 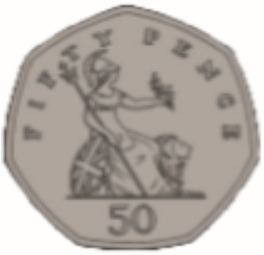

What is the value of each coin?

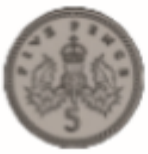 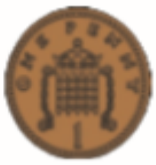

Circle the coin that is worth- £1

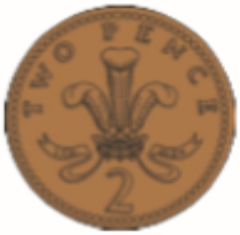 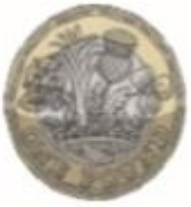 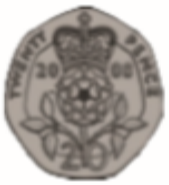

Circle the coin that is worth 2p

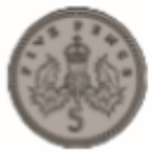

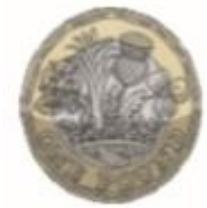

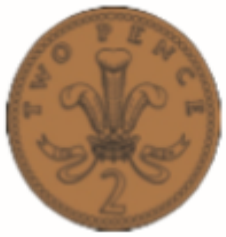

Circle the coin that is worth 50p

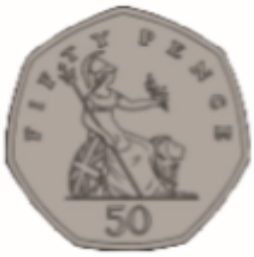

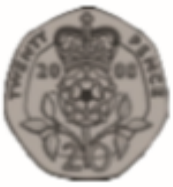

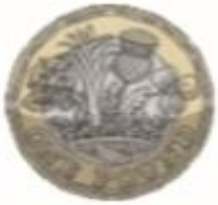

Circle the coin with the <u>lowest</u> value

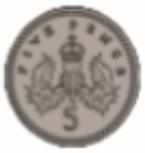

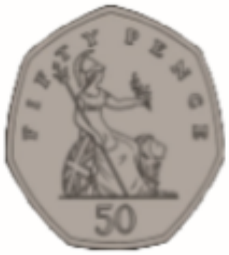

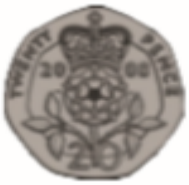

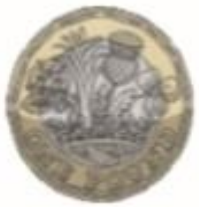

Circle the coin with the <u>lowest</u> value

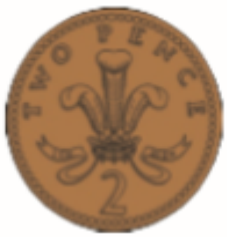

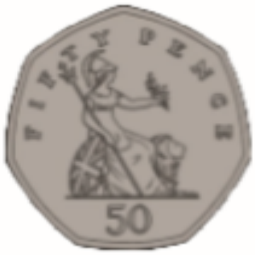

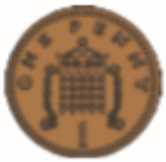

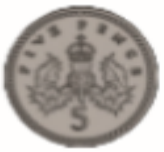

Circle the coin with the <u>lowest</u> value

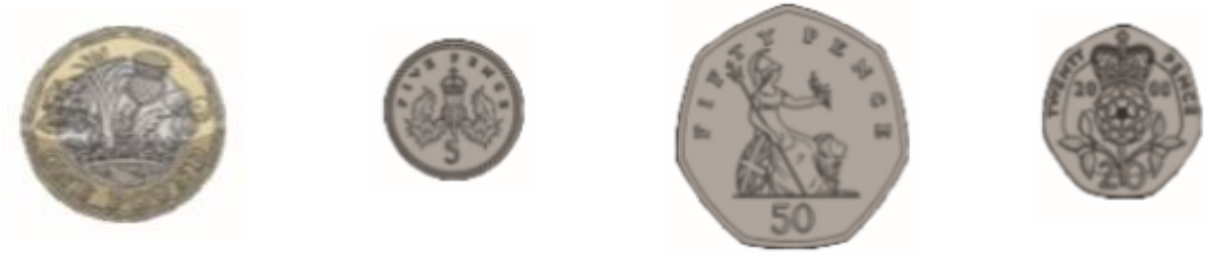

Order the coins from least to most valuable

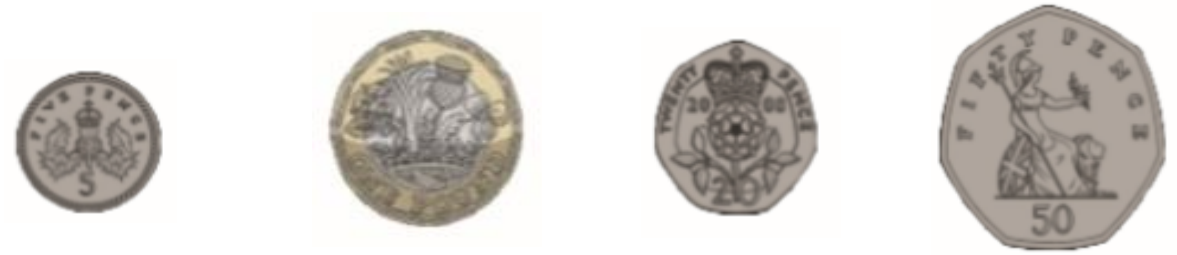

Order the coins from least to most valuable

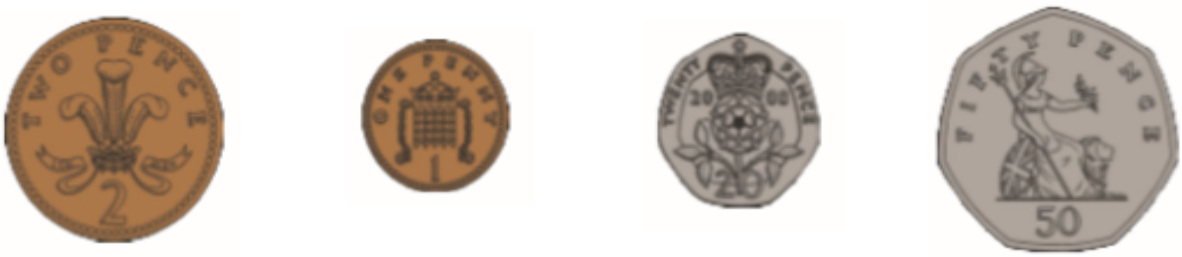

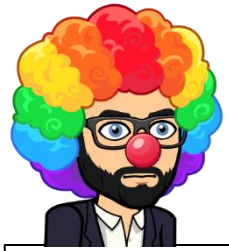

Extension

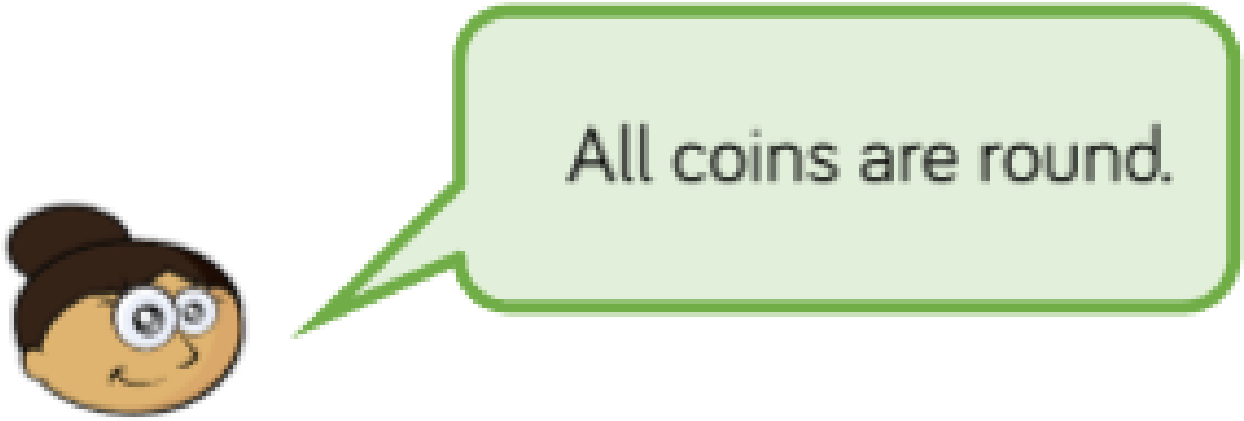

Dora says:

Do you agree with Dora?

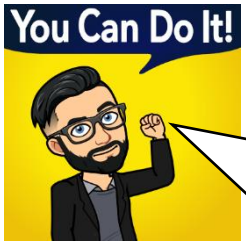

Which is the odd one out?

20 p	8 p	2 p	10 p

Why?

It is time for the big money. We are going to try and recognise notes. Make sure to really look at the note as the value will be written all over it.

What is the value of each note?

B. 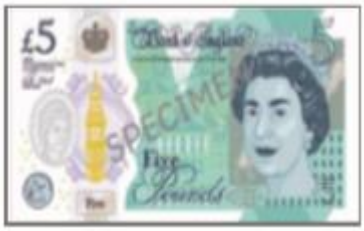

B. 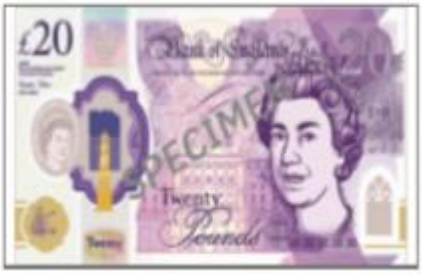

What is the value of each note?

A. 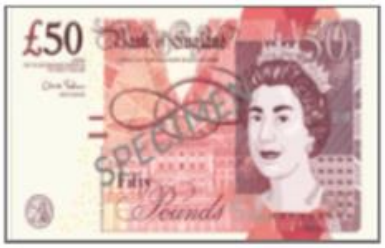

B. 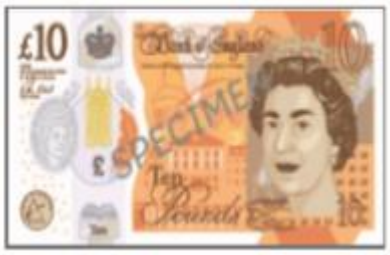

Circle the note that is worth- £5

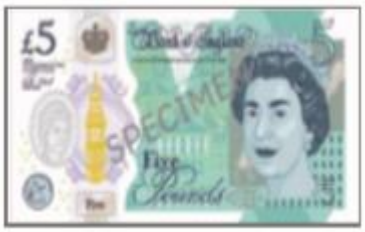

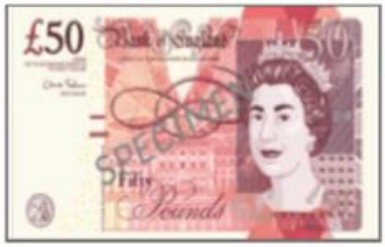

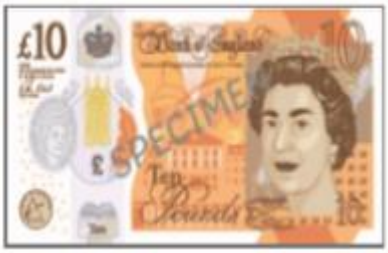

Circle the coin that is worth- £10

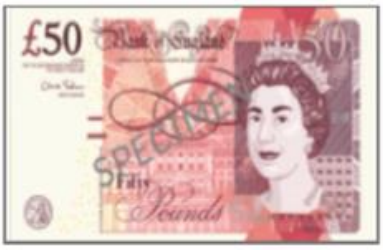

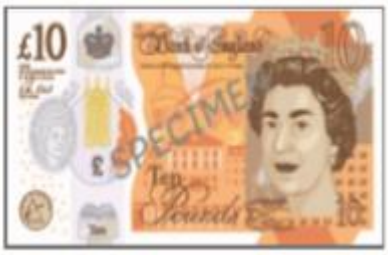

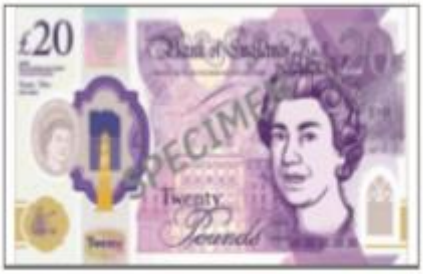

Circle the note with the <u>lowest</u> value

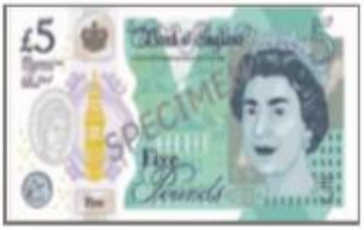

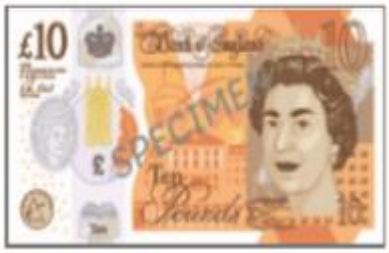

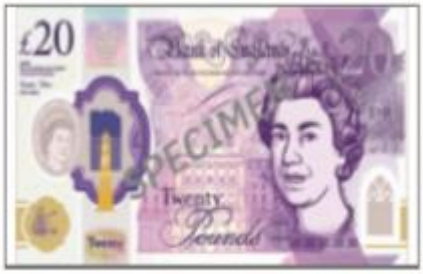

Circle the note with the <u>highest</u> value

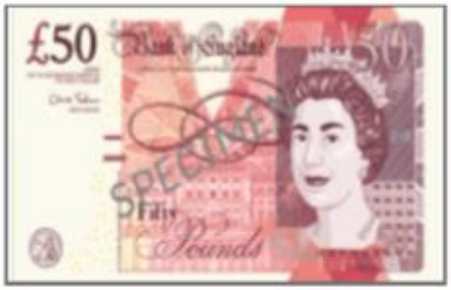

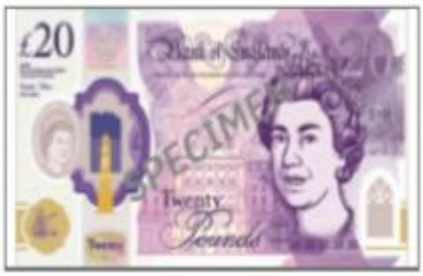

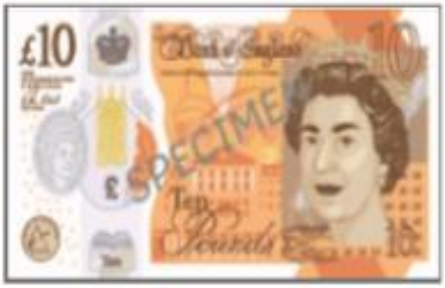

Order the notes from least to most valuable

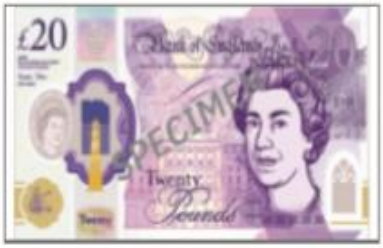

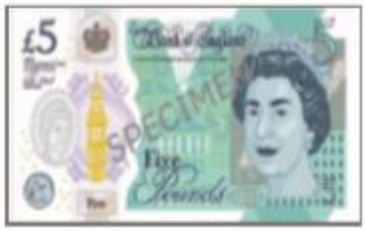

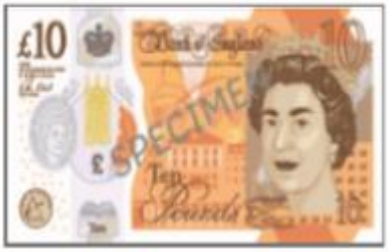

Order the notes from least to most valuable

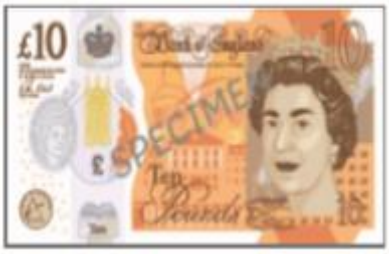

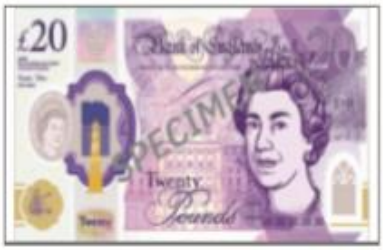

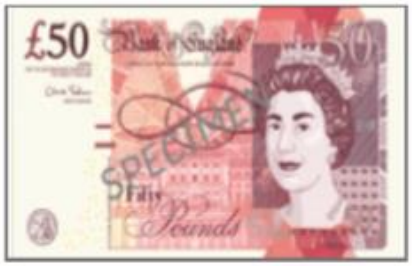

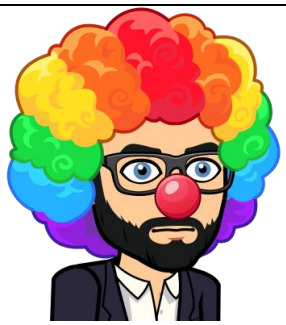

Extension

Alex has offered to give me a 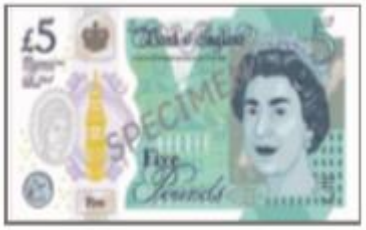

if I give him a 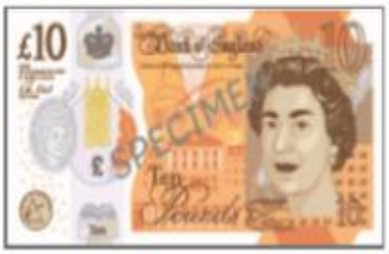

Is that a fair trade?

Explain why

Alex has offered to give me a 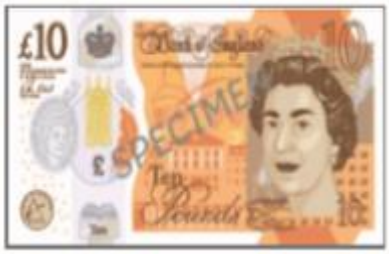

if I give him a 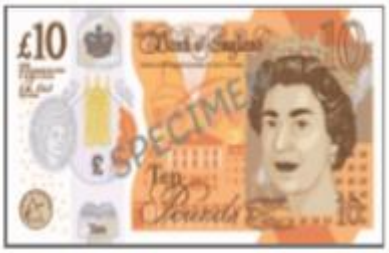

Is that a fair trade?

Explain why