01.03.21

Ordering numbers- Part 1

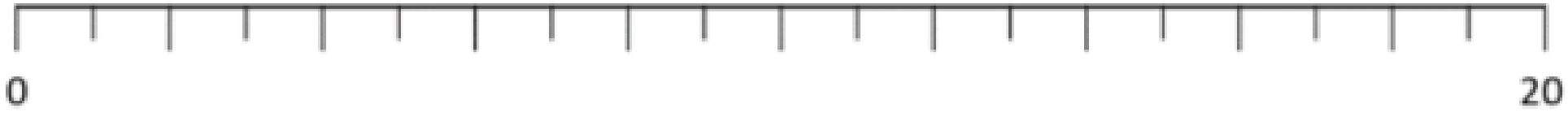

Write the numbers in the correct place below on the number line.

Write all the numbers in the order from Smallest to Biggest.

10	6	12	8

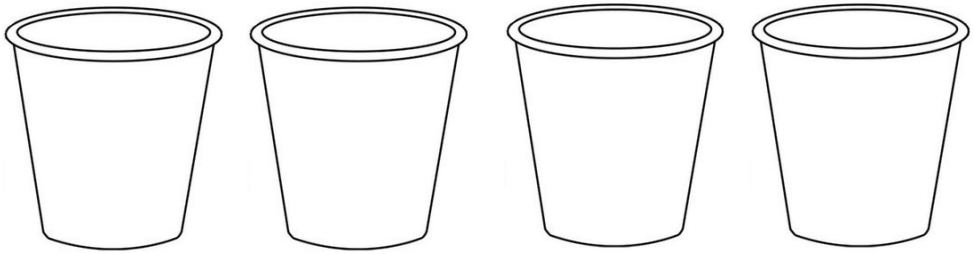

18	19	4	7

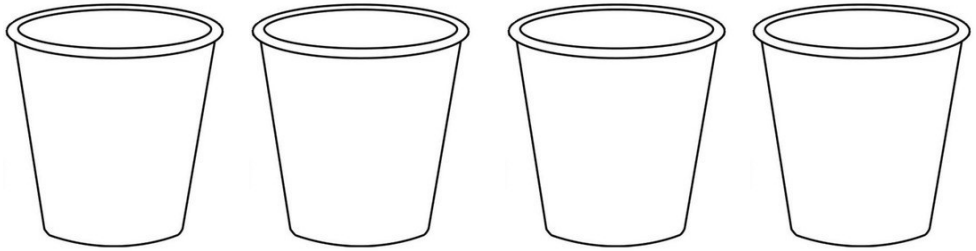

12	13	19	20

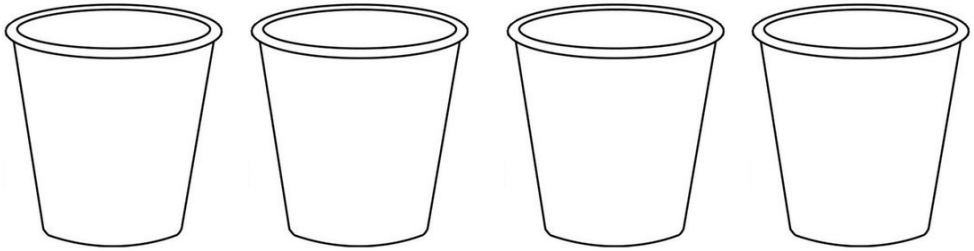

20	10	15	14

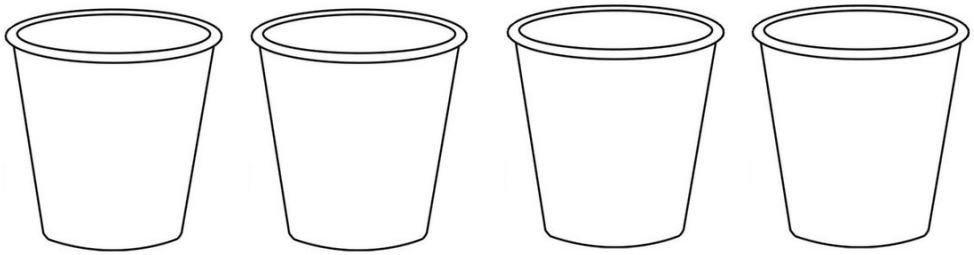

Write all the numbers in the order from Biggest to Smallest.

18	3	9	10

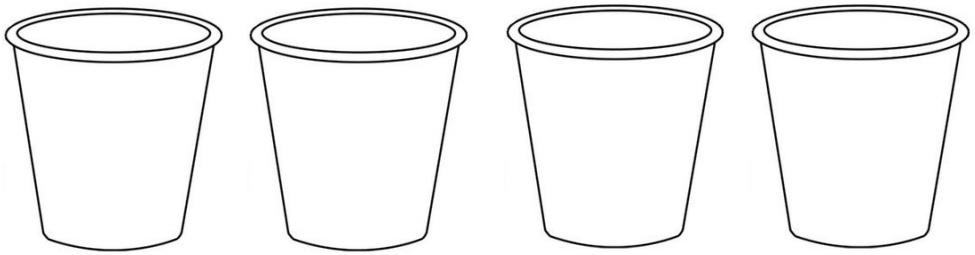

17	13	15	11

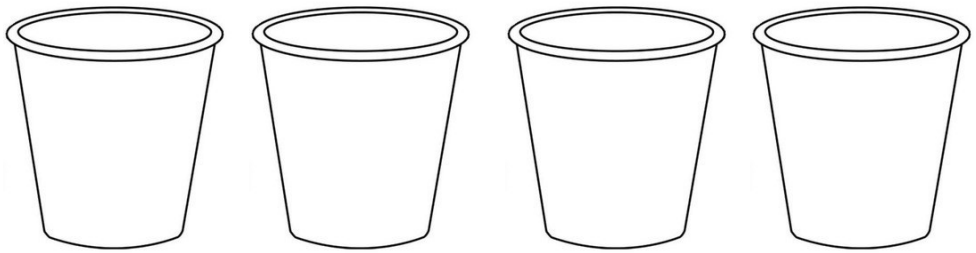

8	9	10	3

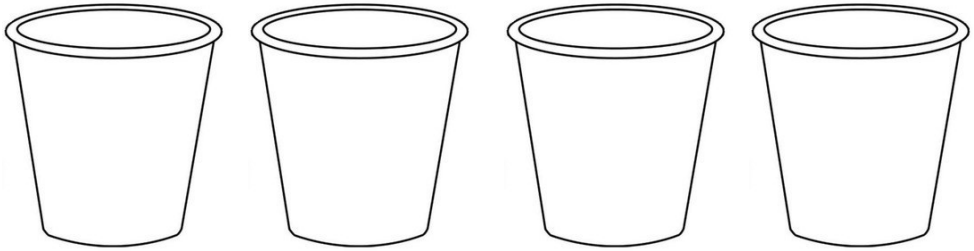

16	14	20	19

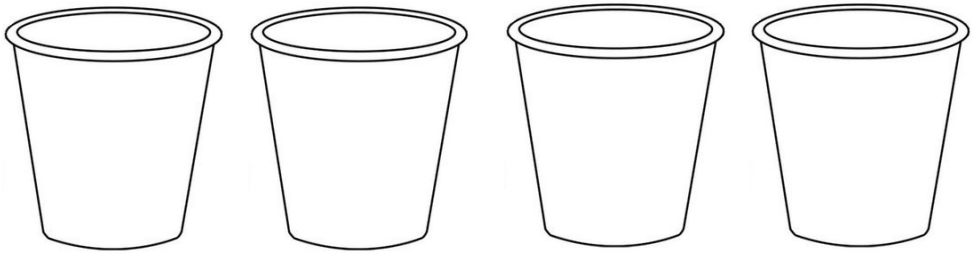

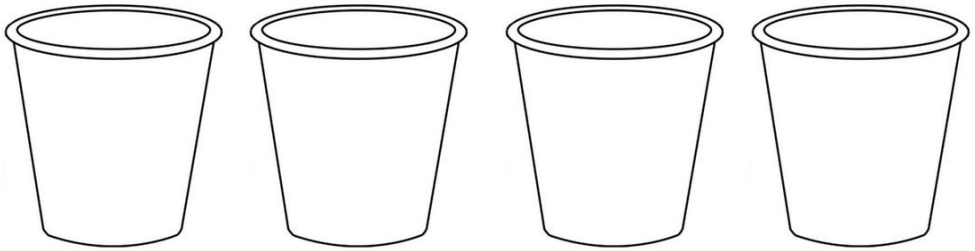

Challenge:

Can you write one for Mr Boyd?

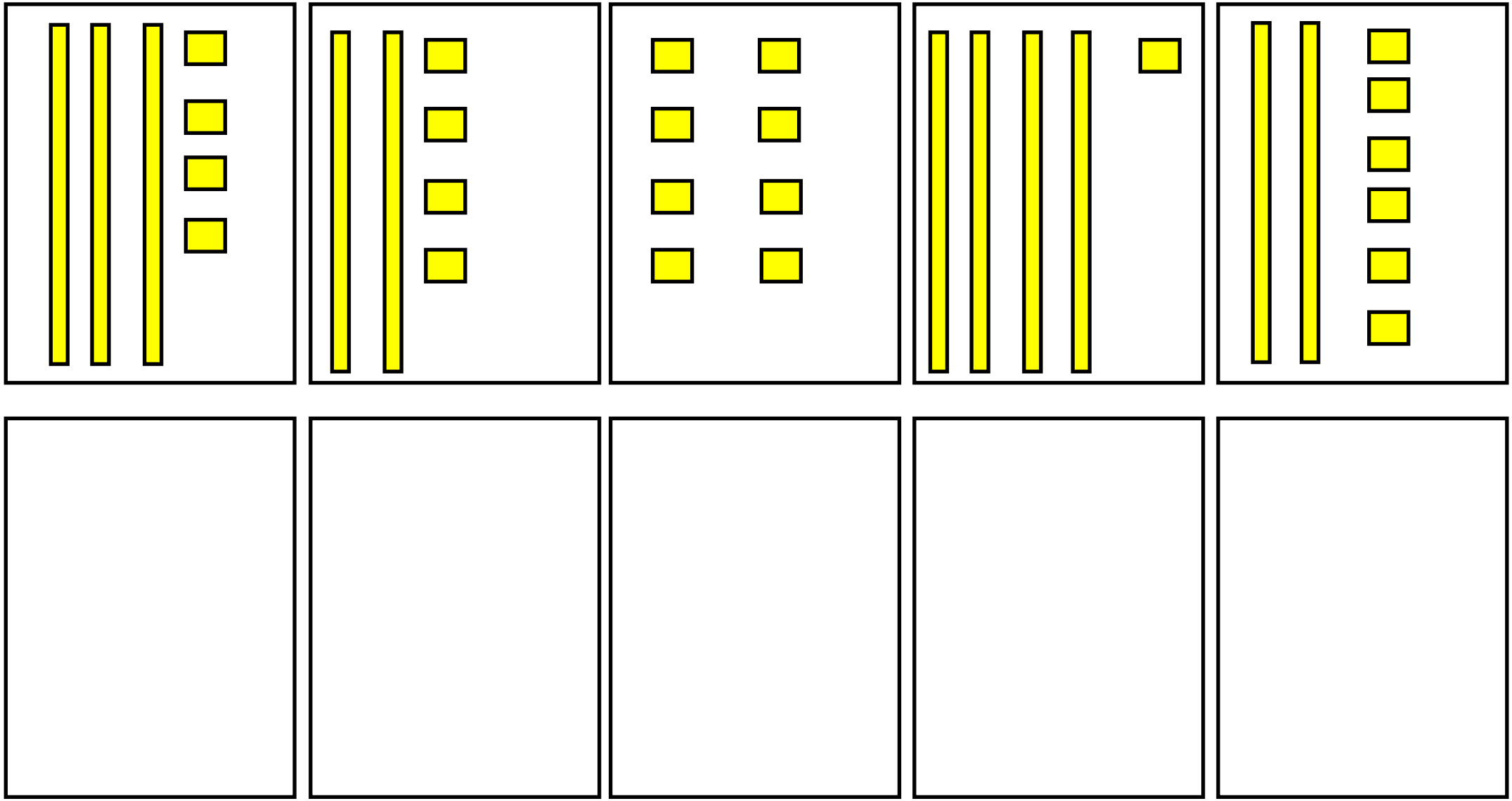

Challenge:

Can you put the 5 groups of objects in order from <u>Smallest</u>

Smallest

Biggest