Calculate the area of these shapes in cm^2.

Each square represents $1cm^2$.

1.

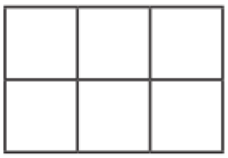

2.

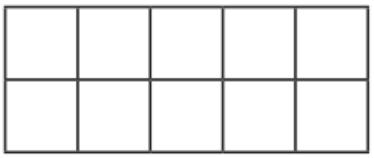

3.

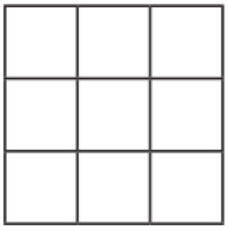

4.

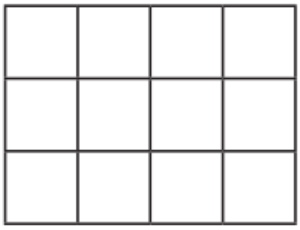

5.

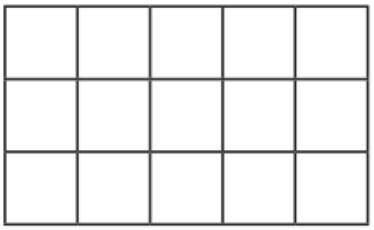

6.

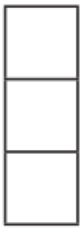

Don't forget to break these into 2 rectangles, work out the areas and then add them together.

7.

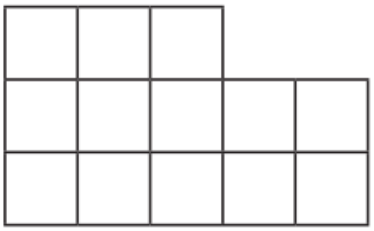

8.

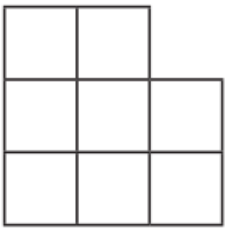

Break the irregular shapes into regular rectangles or squares.

1.

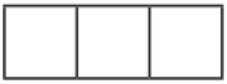

2.

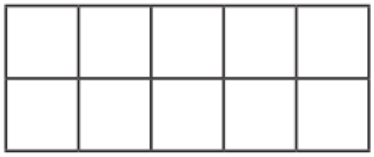

3.

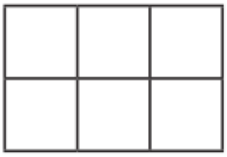

4.

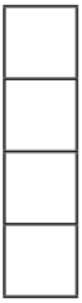

5.

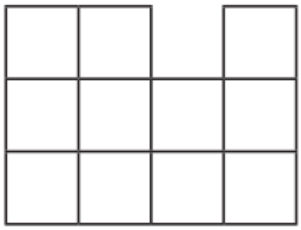

6.

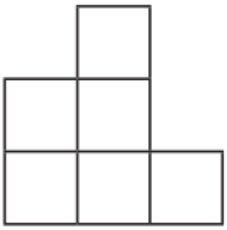

7.

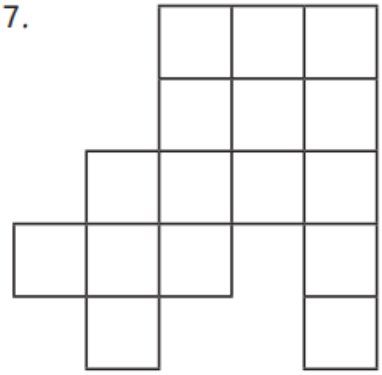

8.

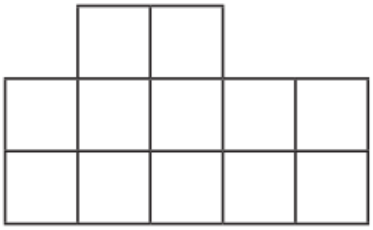

9.

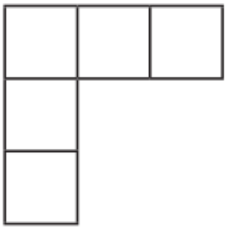

10.

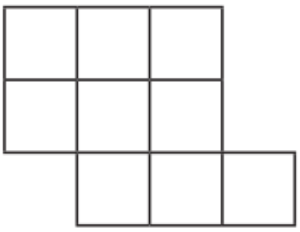

11.

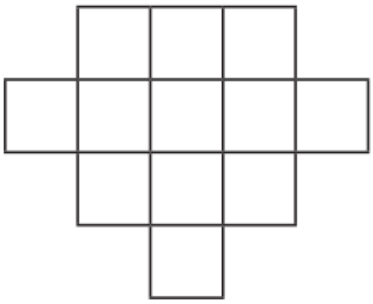